New Year 3 pupils

Number and place value 2

Solving problems involving identifying, representing and estimating numbers using different representations.

Commissioned by The PiXL Club Ltd.
November 2019

This resource is strictly for the use of member schools for as long as they remain members of The PiXL Club. It may not be copied, sold nor transferred to a third party or used by the school after membership ceases. Until such time it may be freely used within the member school.
All opinions and contributions are those of the authors. The contents of this resource are not connected with nor endorsed by any other company, organisation or institution.
PiXL Club Ltd endeavour to trace and contact copyright owners. If there are any inadvertent omissions or errors in the acknowledgements or usage, this is unintended and PiXL will remedy these on written notification.

© Copyright The PiXL Club Limited, 2019

Number free zone

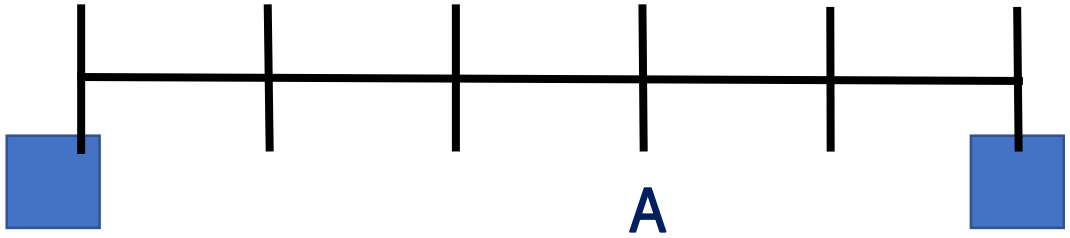

Mohamed is completing a number line.

The numbers increase by the same amount each time.

Mohamed is writing the number at A next.

What number will Mohamed write?

What are the key words?

What do they mean?

Number free zone

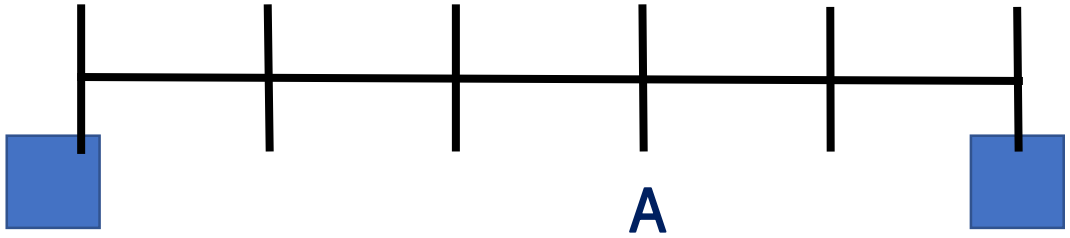

Mohamed is completing a number line.

The numbers increase by the same amount each time.

Mohamed is writing the number at A next.

What number will Mohamed write?

Can you summarise what the question is asking you to do?

Answer free zone

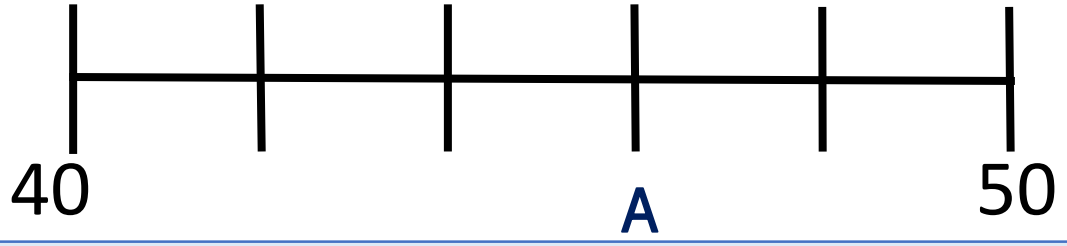

Mohamed is completing a number line.

The numbers increase by the same amount each time.

Mohamed is writing the number at A next.

What number will Mohamed write?

Can you identify the key information?

Answer:

Answer free zone

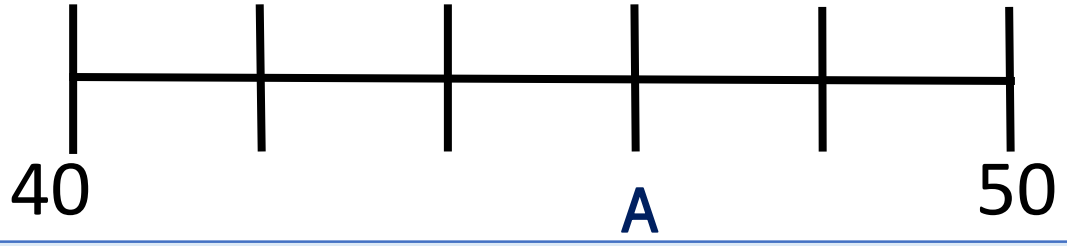

Mohamed is completing a number line.

The numbers increase by the same amount each time.

Mohamed is writing the number at A next.

What number will Mohamed write?

Which operation/s will you need to perform?

Answer:

Answer free zone

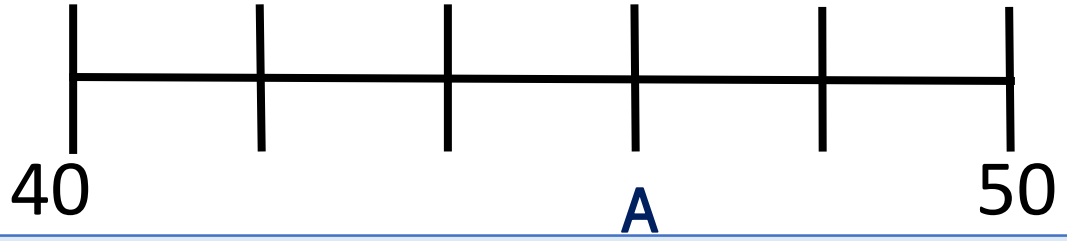

Mohamed is completing a number line.

The numbers increase by the same amount each time.

Mohamed is writing the number at A next.

What number will Mohamed write?

What could help us to work out the solution?

Answer:

Answer free zone

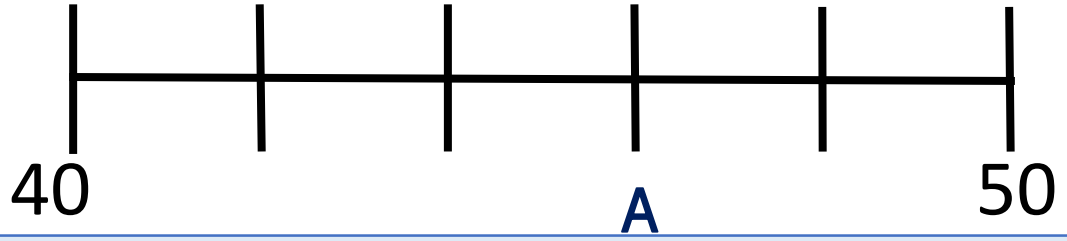

Mohamed is completing a number line.

The numbers increase by the same amount each time.

Mohamed is writing the number at A next.

What number will Mohamed write?

How could you check your answer?

Answer:

Your turn

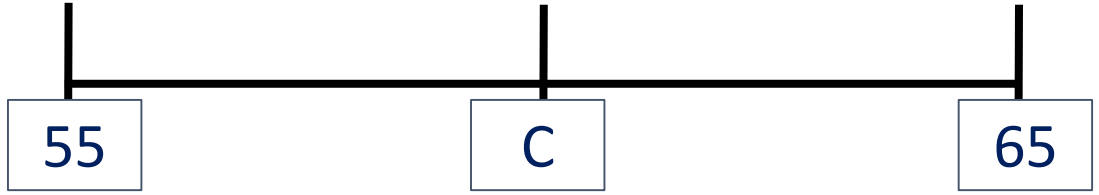

Red class are looking at number lines.

They want to find the missing number to go in Box C.

The numbers increase by the same amount each time.

What number will go in Box C?

Answer:

Your turn

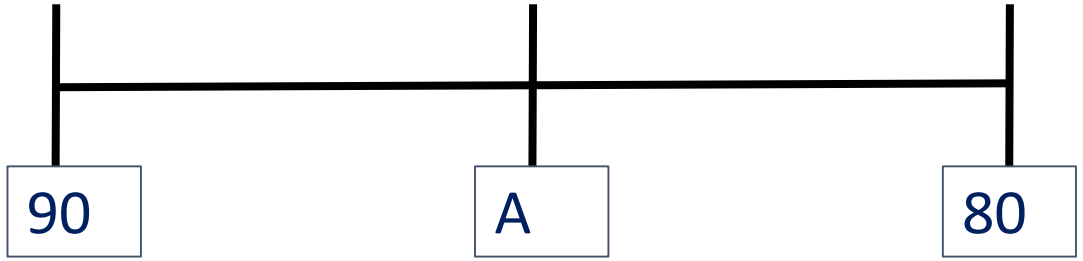

Tony is stuck completing a number line.

He is trying to fill in Box A.

The numbers decrease by the same amount each time.

What number will go in Box A?

Answer: