New Year 3 pupils

Number and place value 1

Solving problems involving counting in 2s, 3s and 5s from 0, and in tens from any number.

Commissioned by The PiXL Club Ltd.
November 2019

This resource is strictly for the use of member schools for as long as they remain members of The PiXL Club. It may not be copied, sold nor transferred to a third party or used by the school after membership ceases. Until such time it may be freely used within the member school.
All opinions and contributions are those of the authors. The contents of this resource are not connected with nor endorsed by any other company, organisation or institution.
PiXL Club Ltd endeavour to trace and contact copyright owners. If there are any inadvertent omissions or errors in the acknowledgements or usage, this is unintended and PiXL will remedy these on written notification.

© Copyright The PiXL Club Limited, 2019

Number free zone

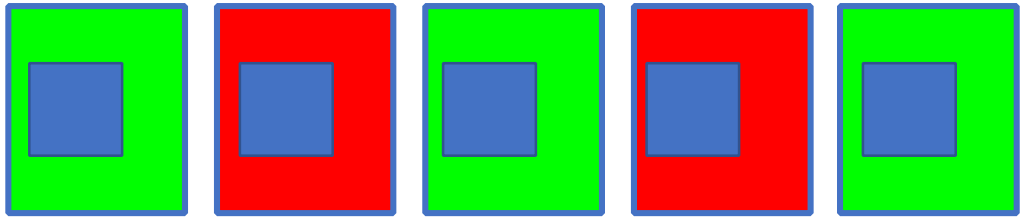

Ali and Salma are sorting cards. The cards are red and green.

They set the cards out to make a pattern.

What number will be on the next green card?

What are the key words?

What do they mean?

Number free zone

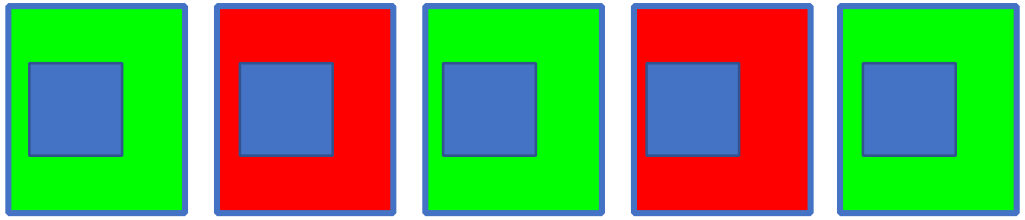

Ali and Salma are sorting cards. The cards are red and green.

They set the cards out to make a pattern.

What number will be on the next green card?

Can you summarise what the question is asking you to do?

Answer free zone

Ali and Salma are sorting cards. The cards are red and green.

They set the cards out to make a pattern.

What number will be on the next green card?

24	34	44	54	64

Can you identify the key information?

Answer:

Answer free zone

Ali and Salma are sorting cards. The cards are red and green.

They set the cards out to make a pattern.

What number will be on the next green card?

24	34	44	54	64

Which operation/s will you need to perform?

Answer:

Answer free zone

Ali and Salma are sorting cards. The cards are red and green.

They set the cards out to make a pattern.

What number will be on the next green card?

24	34	44	54	64

What could help us to work out the solution:

- jottings?
- a bar model?
- a number line?
- a calculation?

Answer:

Answer free zone

Ali and Salma are sorting cards. The cards are red and green.

They set the cards out to make a pattern.

What number will be on the next green card?

24	34	44	54	64

How could you check your answer?

Answer:

Your turn

Holly and Mohamed are playing a game.

They take it in turns to take numbers away. They take them away in the following order:

87 77 67 57 47

What is the next number they will take away?

Answer:

Your turn

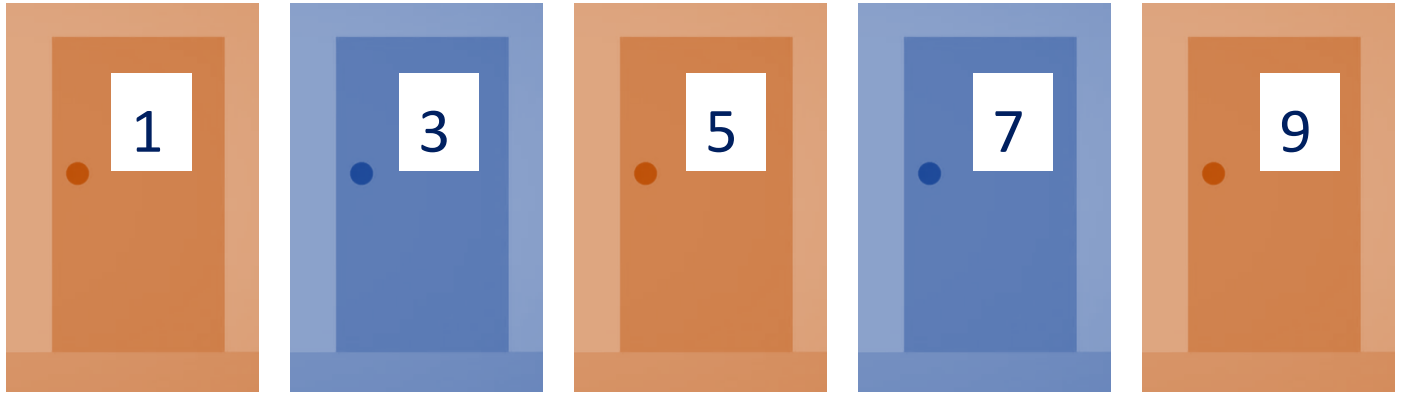

In a street, all houses with odd numbers are on one side.

The houses go up in the following order:

Which number will be on the next orange door?

Answer: