Level 1 – Remember to read along the bottom line and then up the side

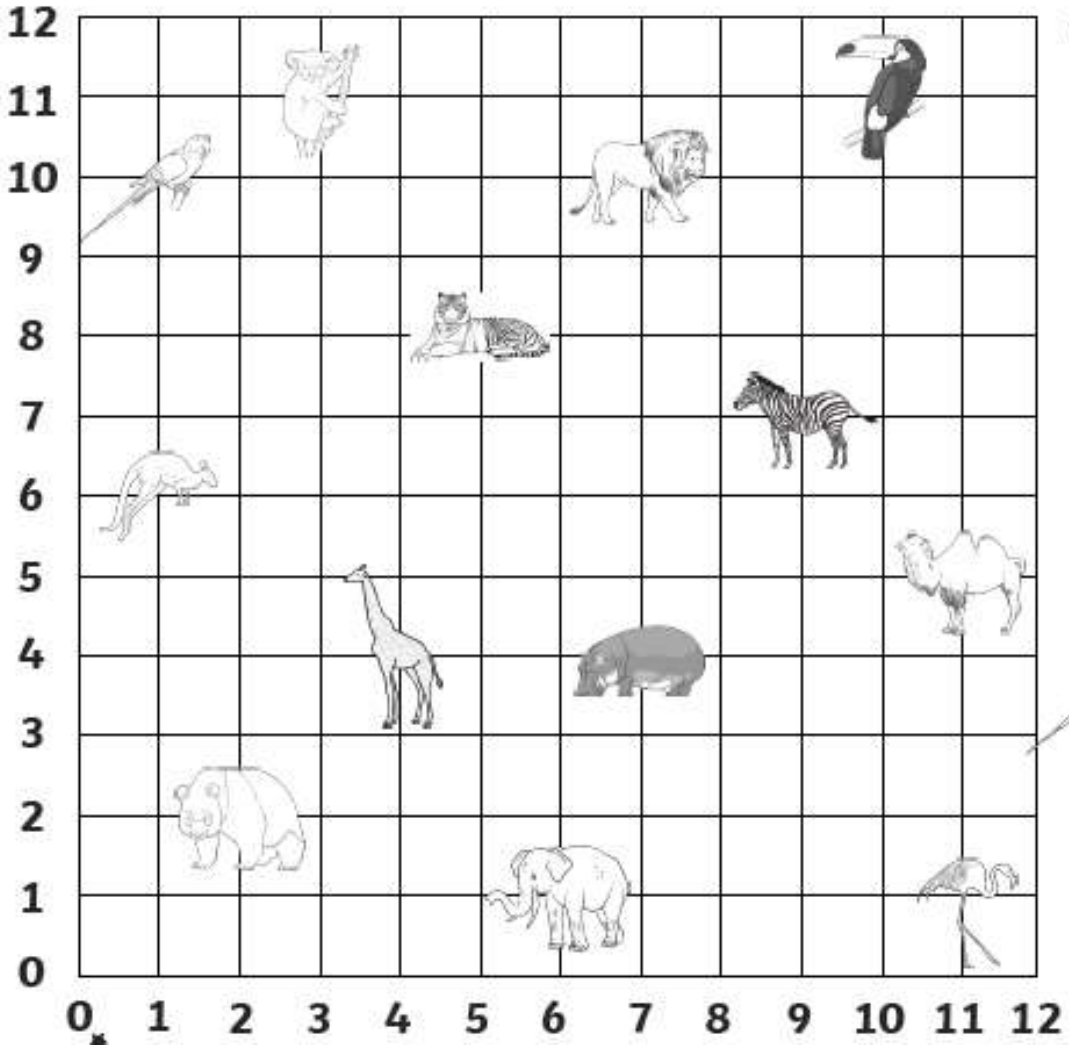

Write the coordinates for the zoo animals:

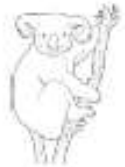 = (,)

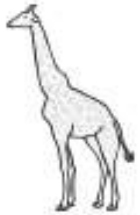 = (,)

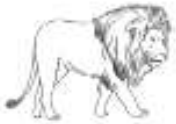 = (,)

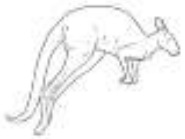 = (,)

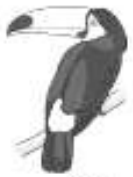 = (,)

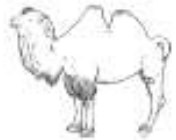 = (,)

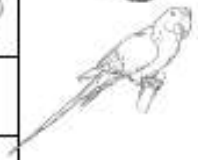 = (,)

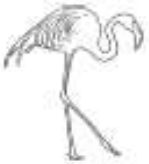 = (,)

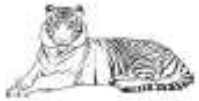 = (,)

Level 2

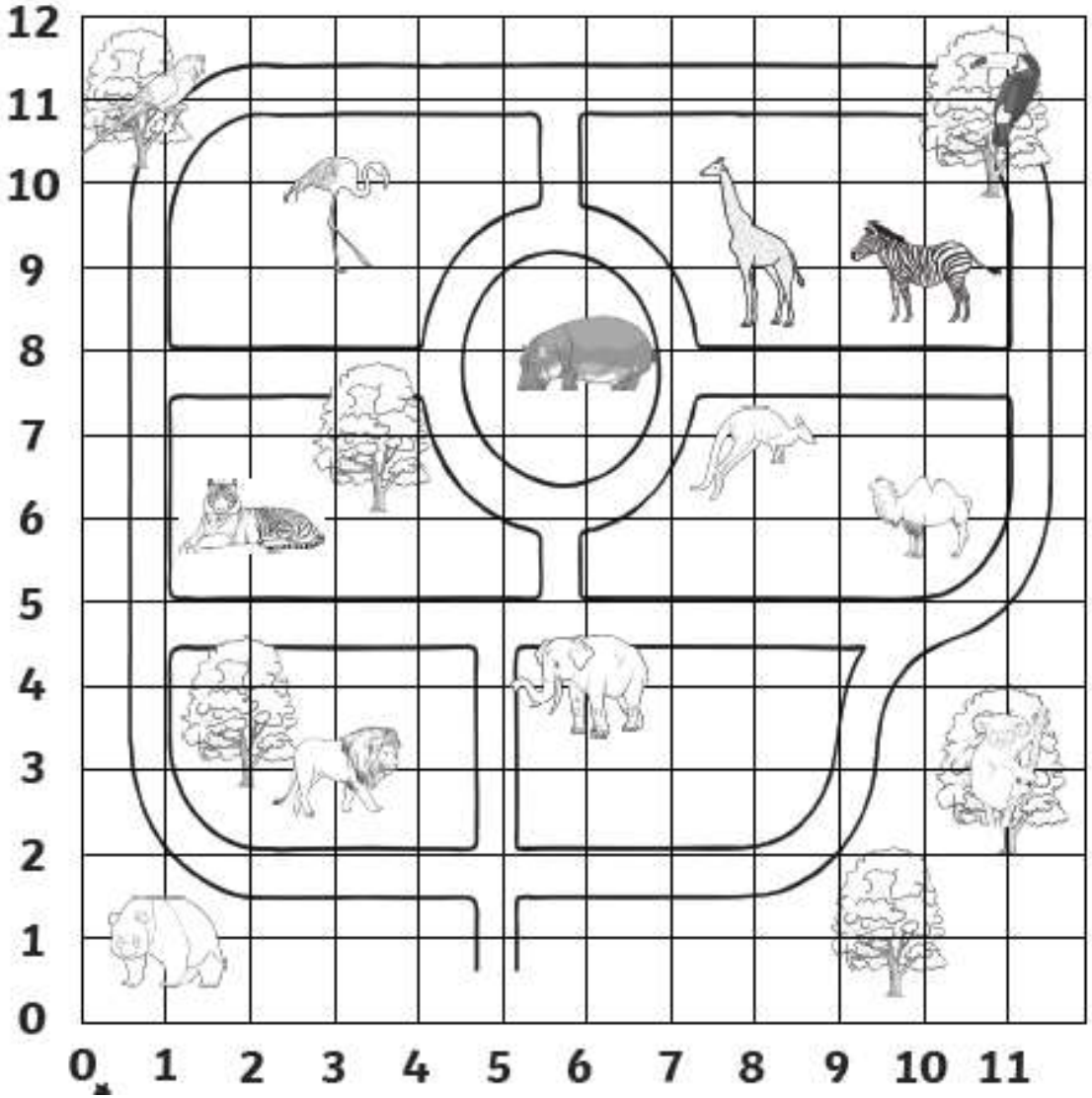

Which animal is at these coordinates on the zoo map?

(11,11) = _____ (2,6) = _____

(6,8) = _____ (3,10) = _____

(11,3) = _____ (1,1) = _____

Write the coordinates of these animals on the zoo map:

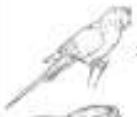 = _____ 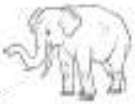 = _____

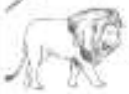 = _____ 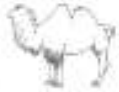 = _____

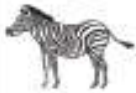 = _____ 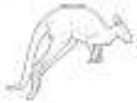 = _____

Draw your own zoo animals at these coordinates on the map:

(6,1) **(2,9)** **(7,3)**

(8,3) **(8,6)** **(11,1)**