These get harder as you go through, choose the levels that's right for you or you can complete them all.

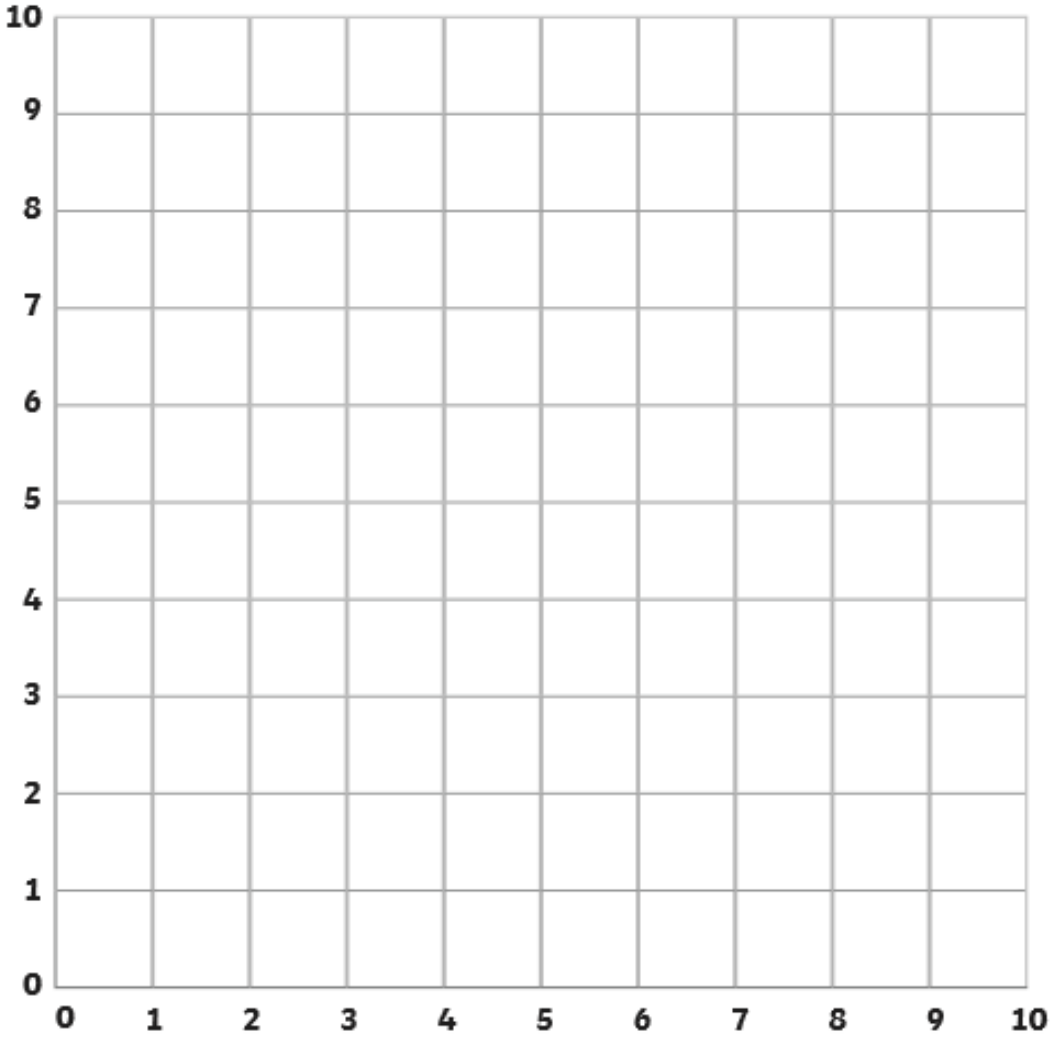

Draw the lines made by these coordinates. Use a different colour for each line.

(3,1) (0,4) (0,5) (1,6) (2,6) (3,5) (4,6) (5,6) (6,5) (6,4) (3,1)

(5,5) (2,8) (2,9) (3,10) (4,10) (5,9) (6,10) (7,10) (8,9) (8,8) (5,5)

What shape do they make together?

_____

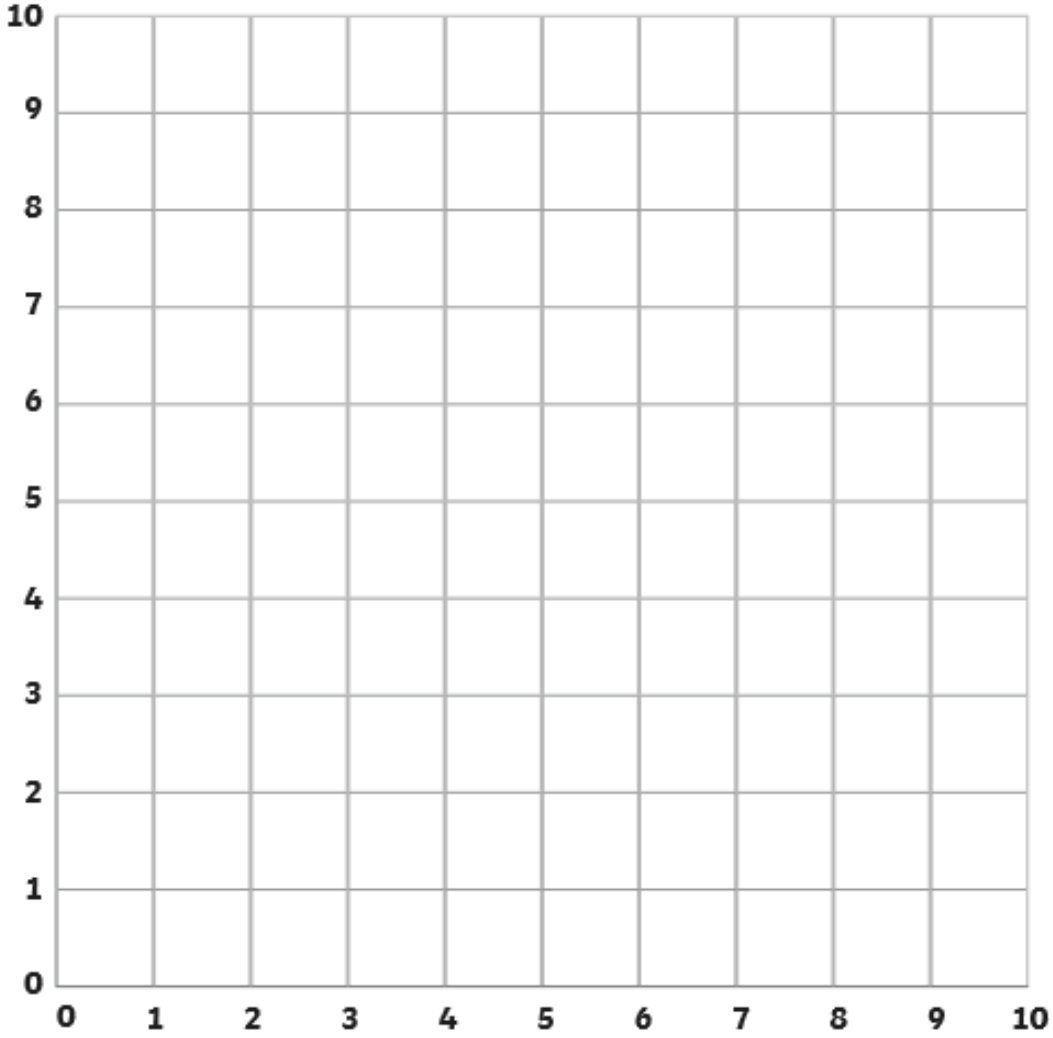

Draw the lines made by these coordinates. Use a different colour for each line.

(6,0) (8,1) (9,2) (10,4) (10,6) (9,8) (8,9) (6,10) (4,10)

(6,0) (4,0) (2,1) (1,2) (0,4) (0,6) (1,8) (2,9) (4,10)

(3,6) (4,7) (3,8) (2,7) (3,6)

(1,7) (2,8) (4,9)

(6,9) (8,8) (9,7)

(6,7) (7,7) (8,6)

(3,4) (4,3) (6,3) (7,4) (6,2) (4,2) (3,4)

What shape do they make together?

_____

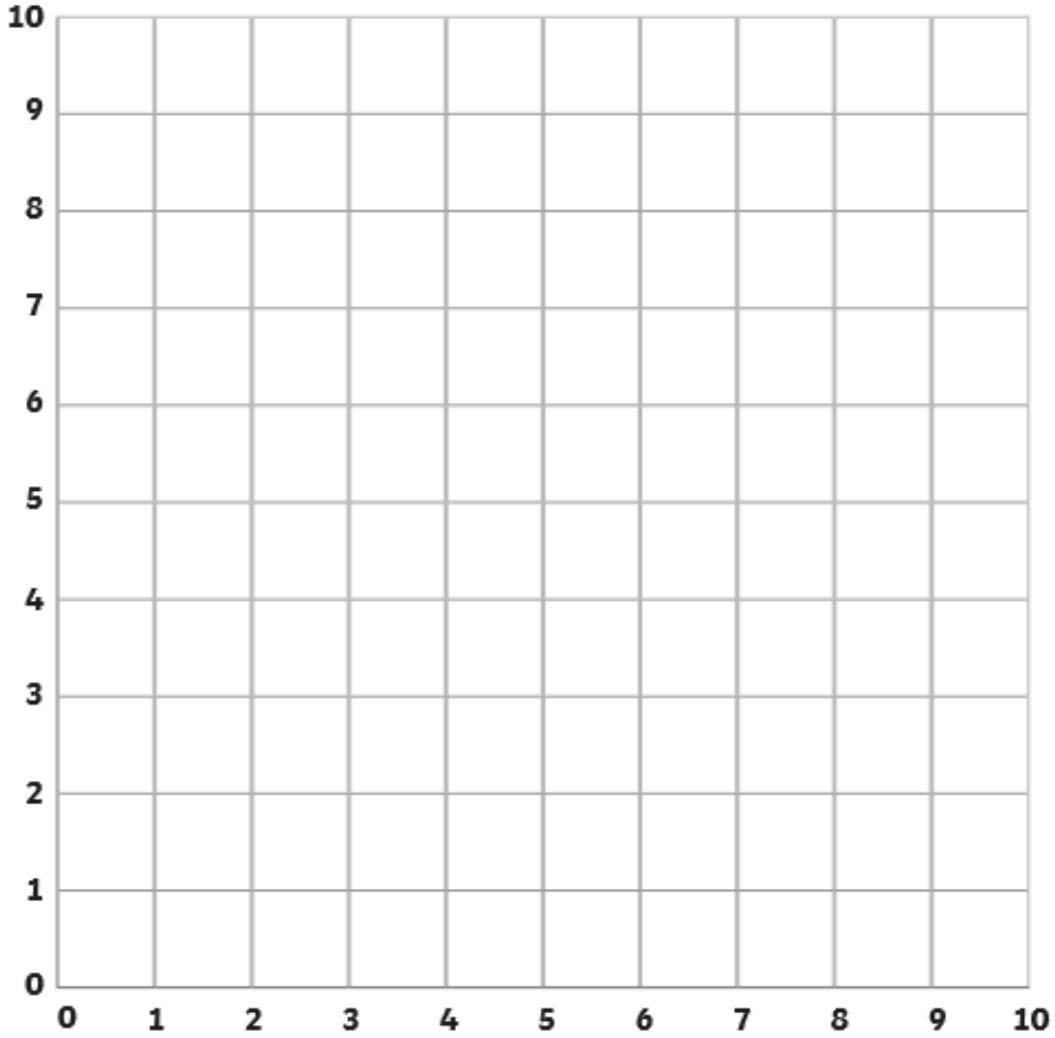

Draw the lines made by these coordinates. Use a different colour for each line.

(8,1) (7,0) (5,0) (3,1) (4,4) (2,3) (0,4) (0,5) (1,6) (3,7)

(3,7) (2,9) (4,8)

(7,4) (6,3) (6,2) (7,1) (9,1) (10,2) (9,2) (10,4) (10,5) (9,6) (9,4) (8,3) (7,4)

(9,6) (10,6) (9,7) (8,7) (7,8) (6,8) (6,9) (5,8) (5,9) (4,8)

(5,8) (6,7) (7,7) (6,6) (6,4) (7,5) (7,6) (8,7)

(7,5) (8,5) (7,4)

(4,6)

What shape do they make together?

_____